Erbij

GROEP 1/2

Naam: .....

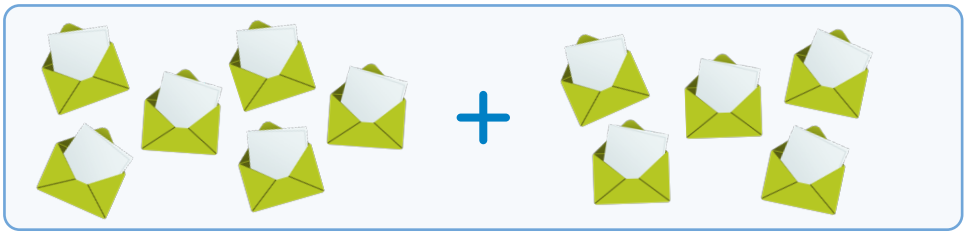

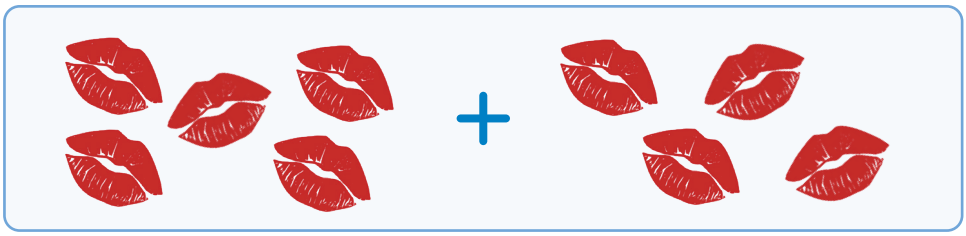

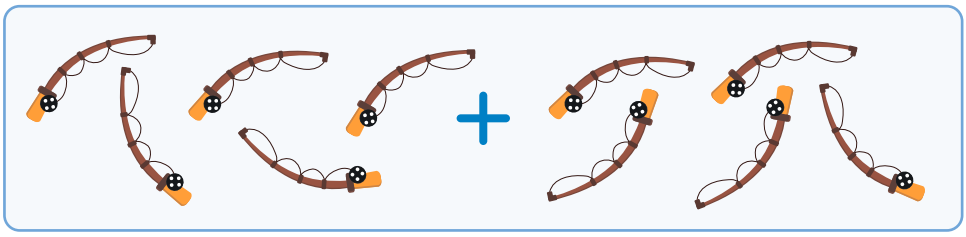

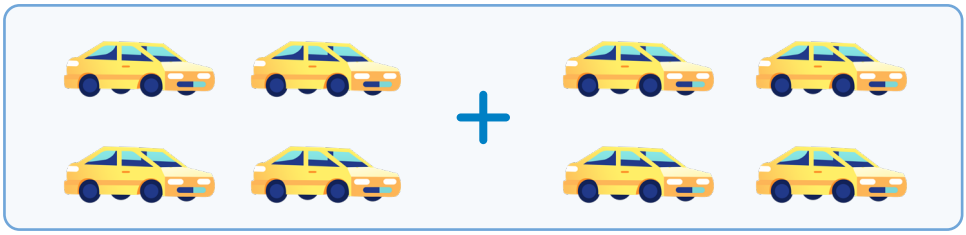

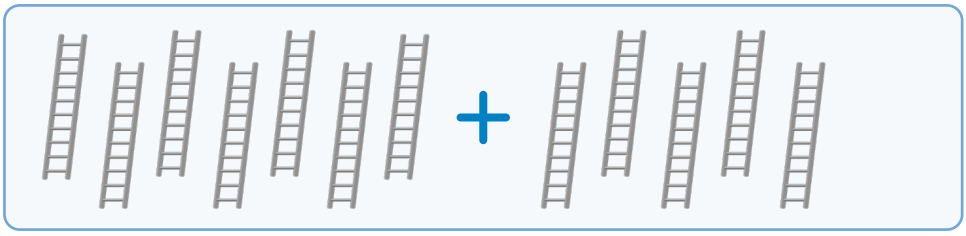

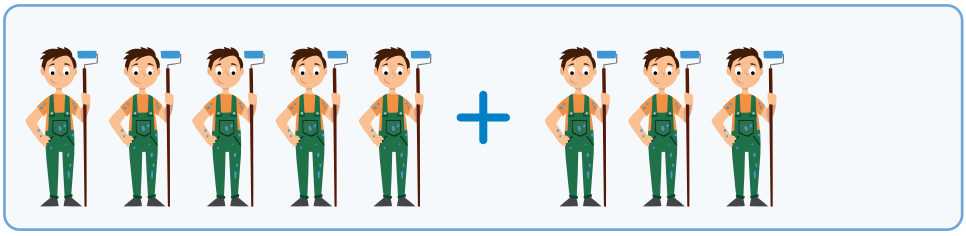

Hoeveel is het samen? Schrijf op.